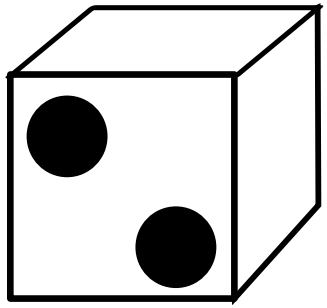

1 2 3 4

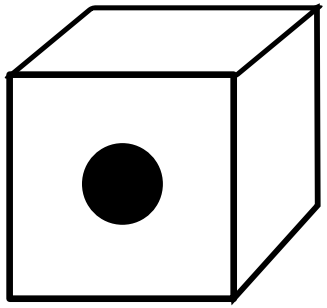

1 2 3 4

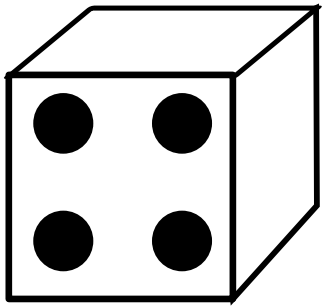

1 2 3 4

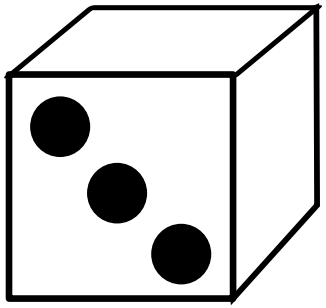

1 2 3 4

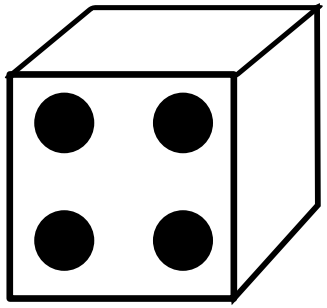

1 2 3 4

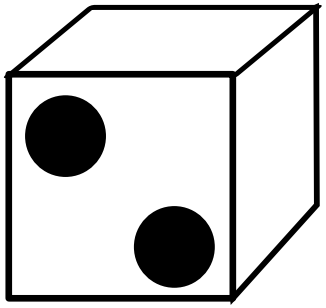

1 2 3 4

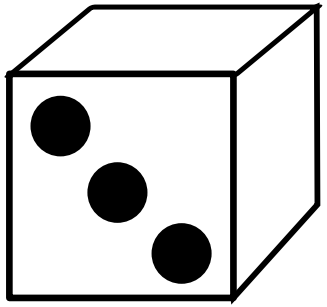

1 2 3 4

RODEA EL NÚMERO QUE CORRESPONDE A LA CANTIDAD DE PUNTOS

Más fichas y juegos educativos en www.vedoque.com