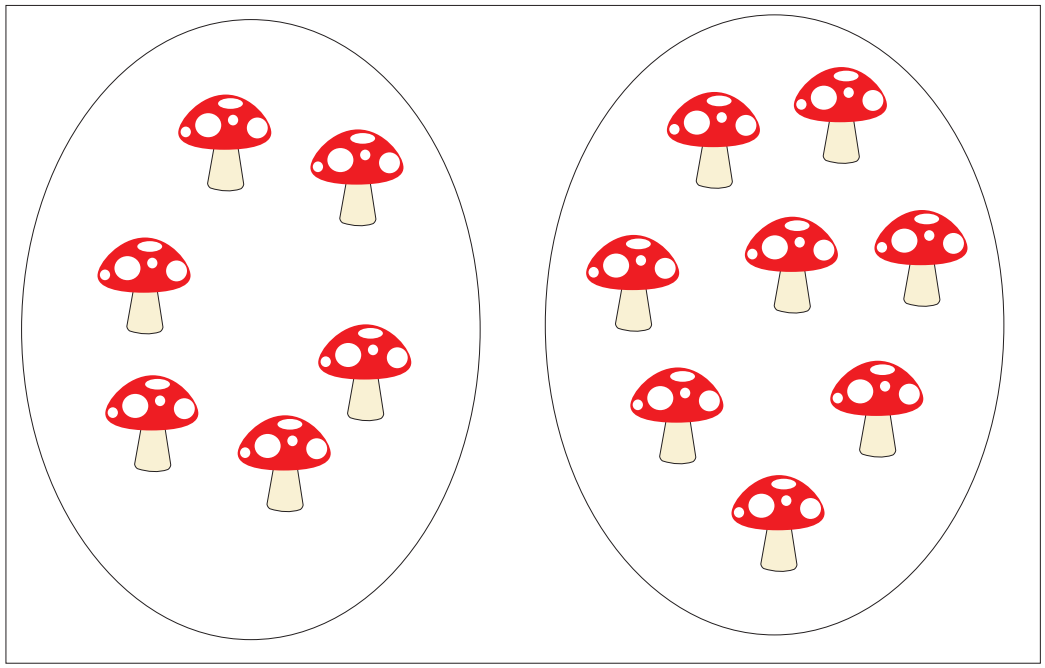

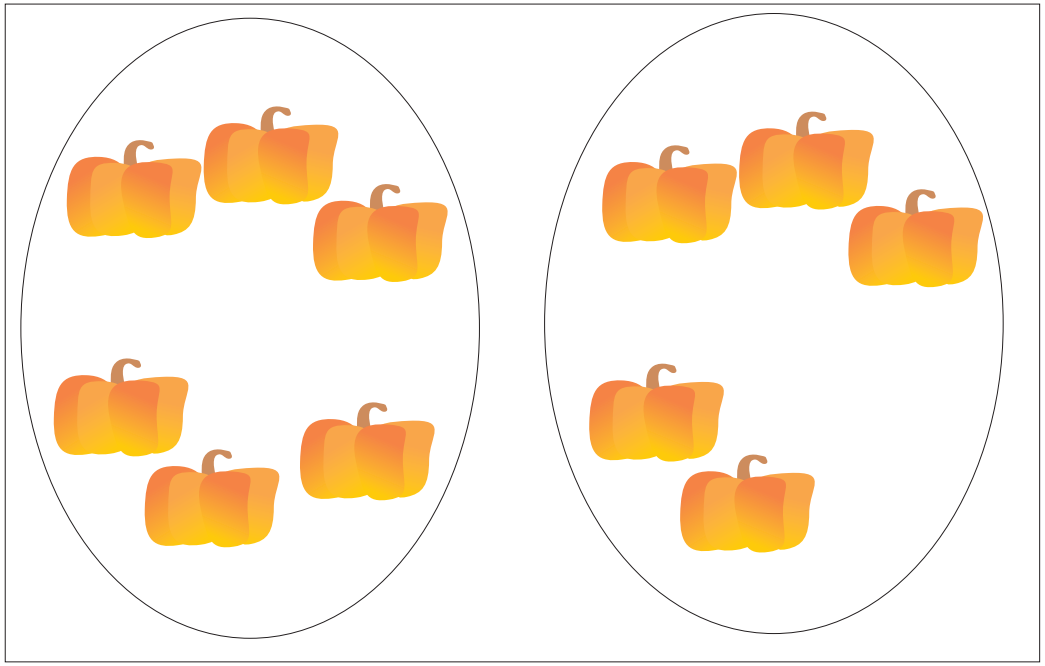

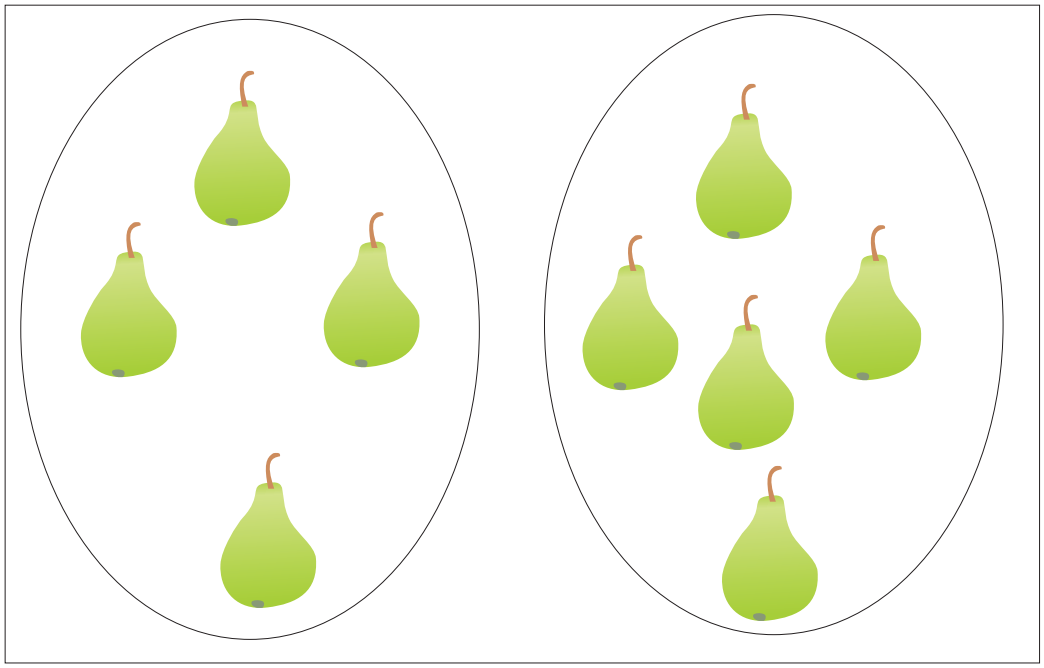

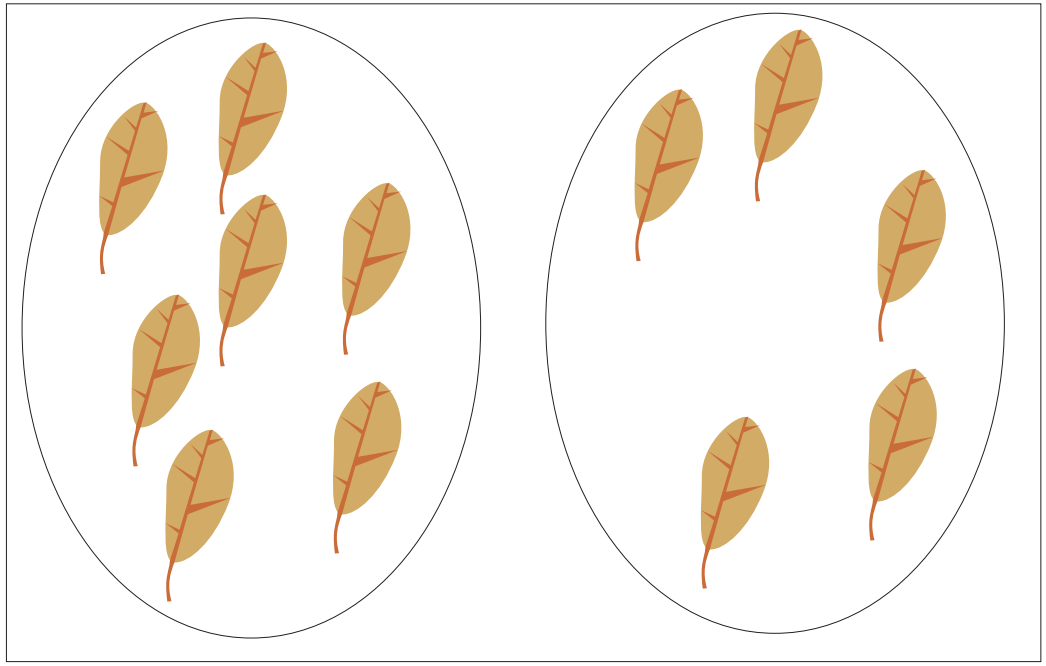

COLOREA EL CONJUNTO DE CADA PAREJA QUE TENGA MÁS ELEMENTOS

Tienes más materiales educativos en http://vedoque.blogspot.com

1 2 3 4 6 7 8 9

1 2 3 4 5 6 8 9

1 2 4 5 6 7 8 9

1 2 3 4 5 7 8 9

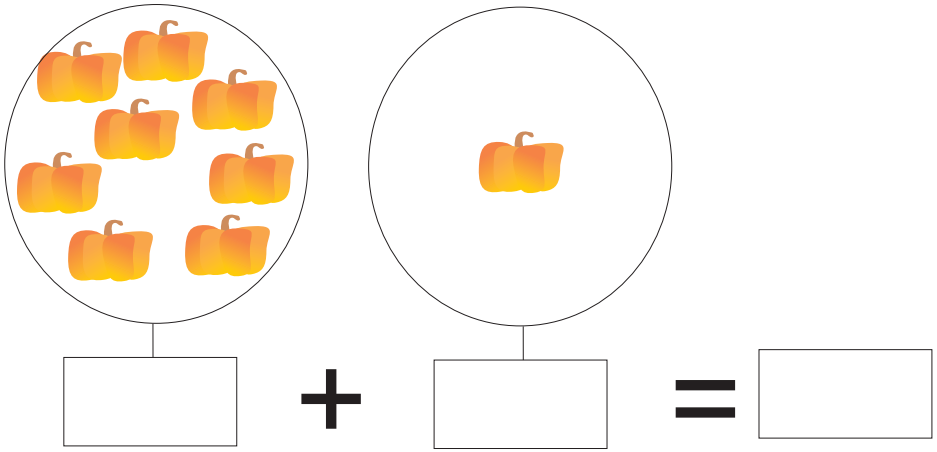

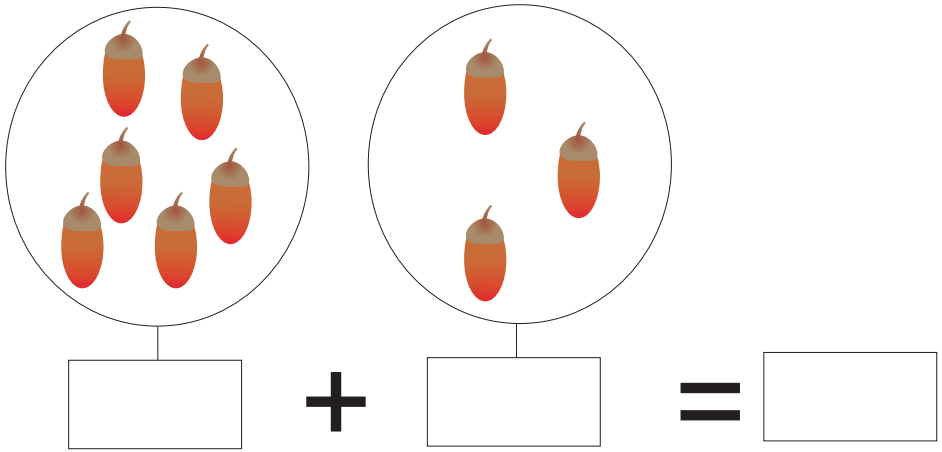

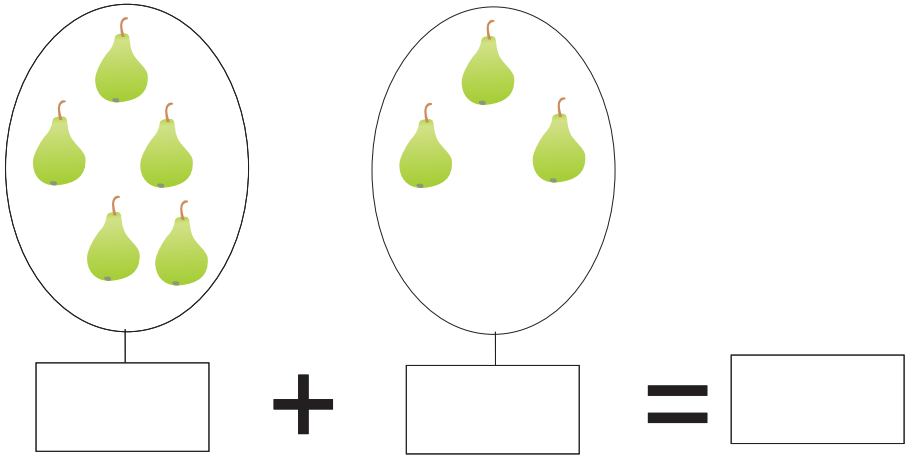

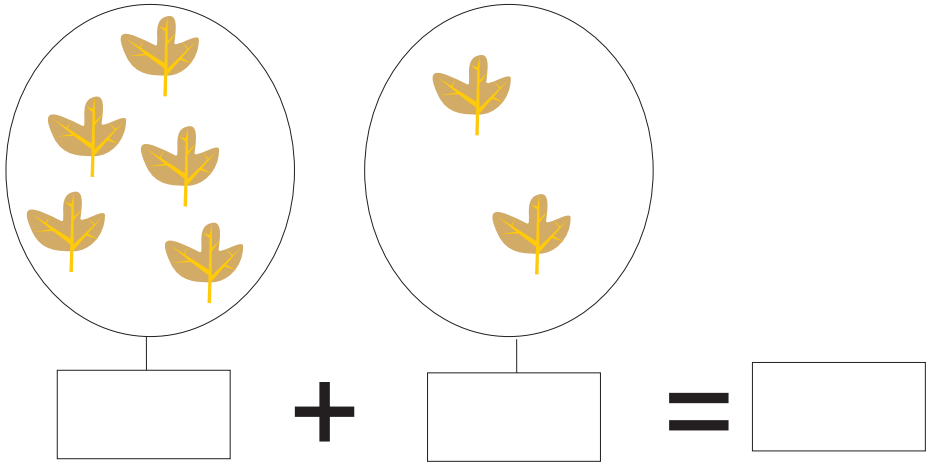

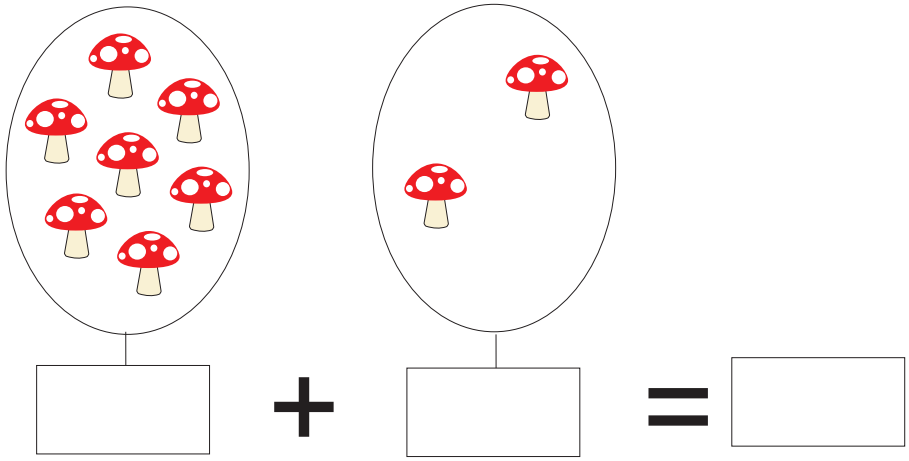

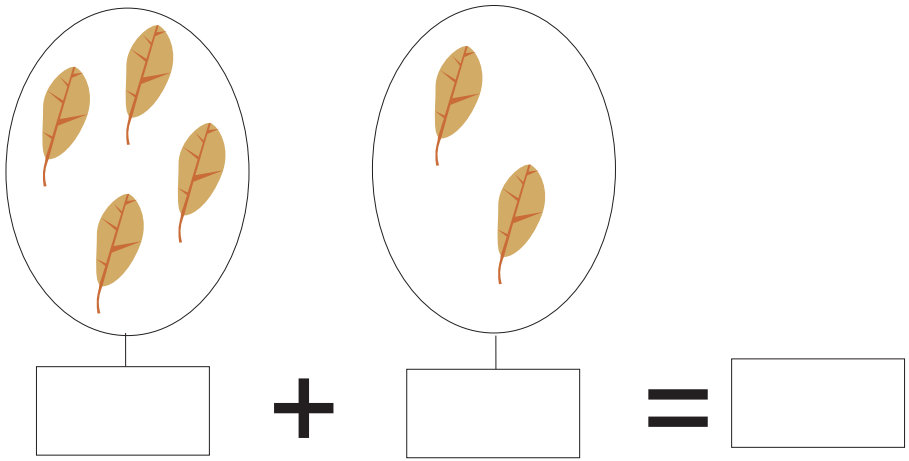

ESCRIBE EL NÚMERO QUE FALTA EN CADA UNA DE LAS SERIES

Tienes más materiales educativos en http://vedoque.blogspot.com

Tienes más materiales educativos en http://vedoque.blogspot.com