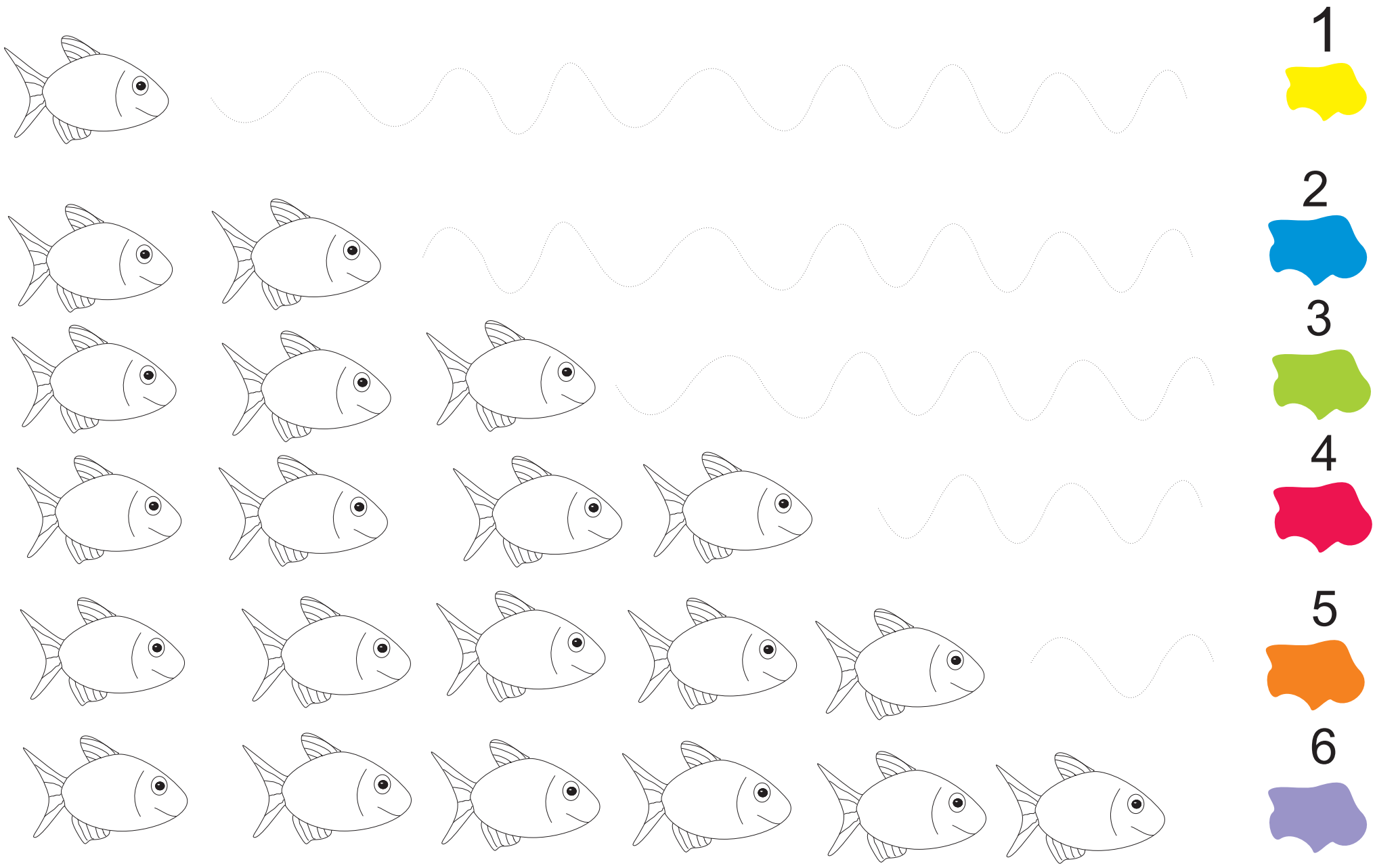

PINTA DE CADA COLOR EL NÚMERO DE PECES QUE SE INDICA

Tienes más materiales educativos en http://vedoque.blogspot.com

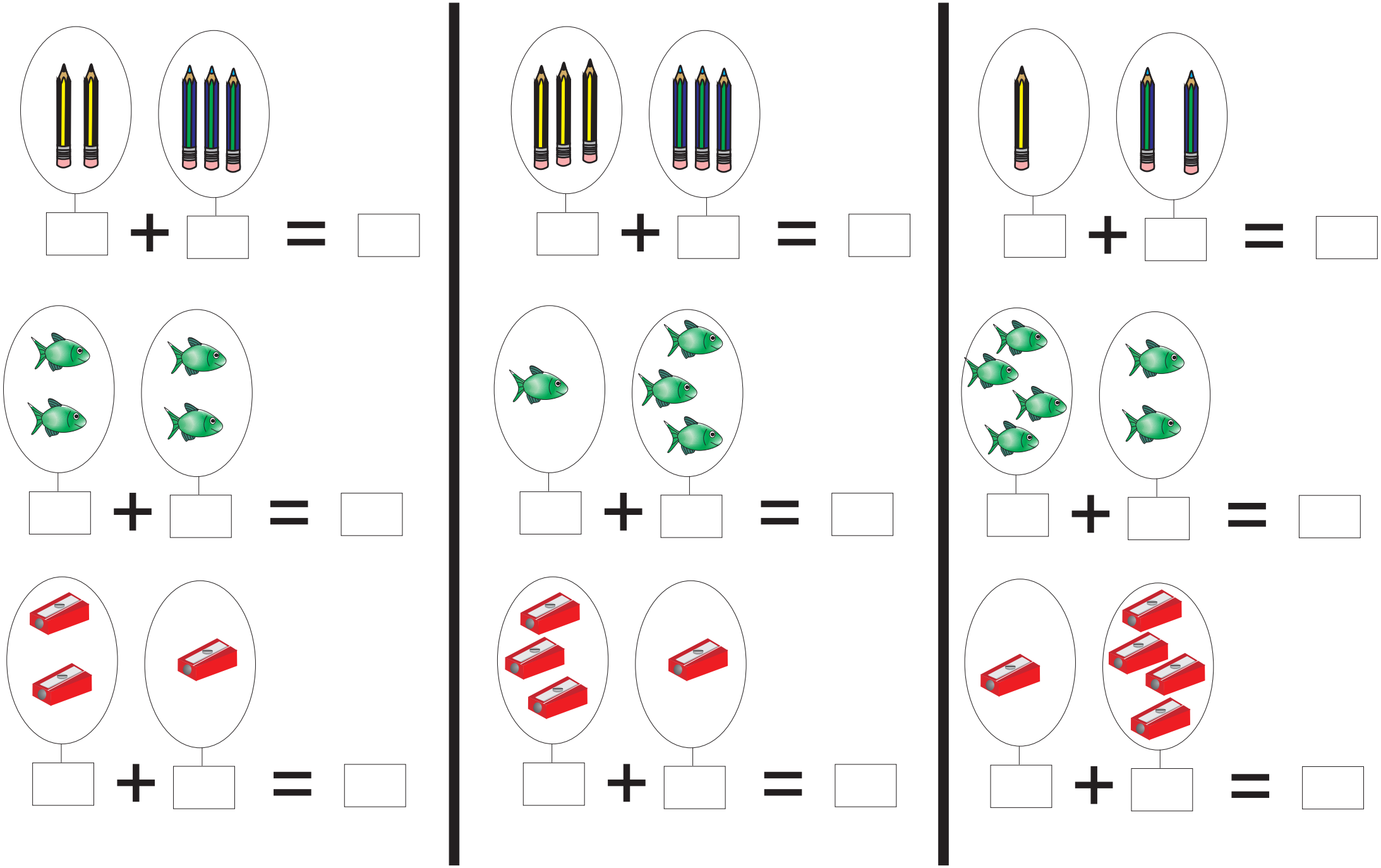

Tienes más materiales educativos en http://vedoque.blogspot.com

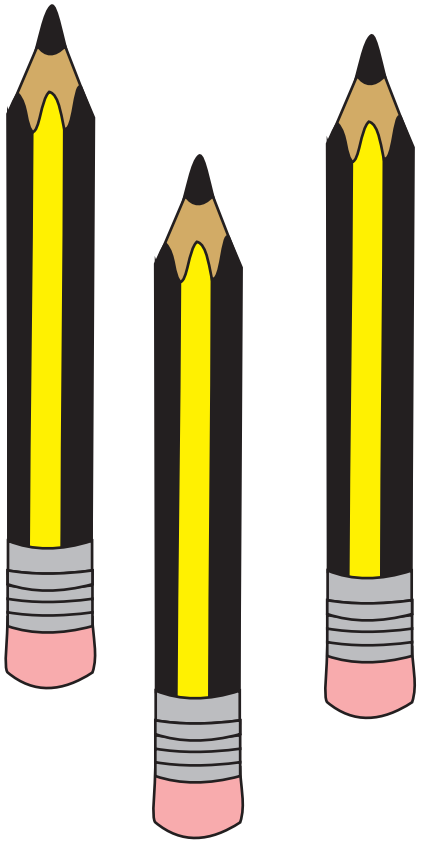

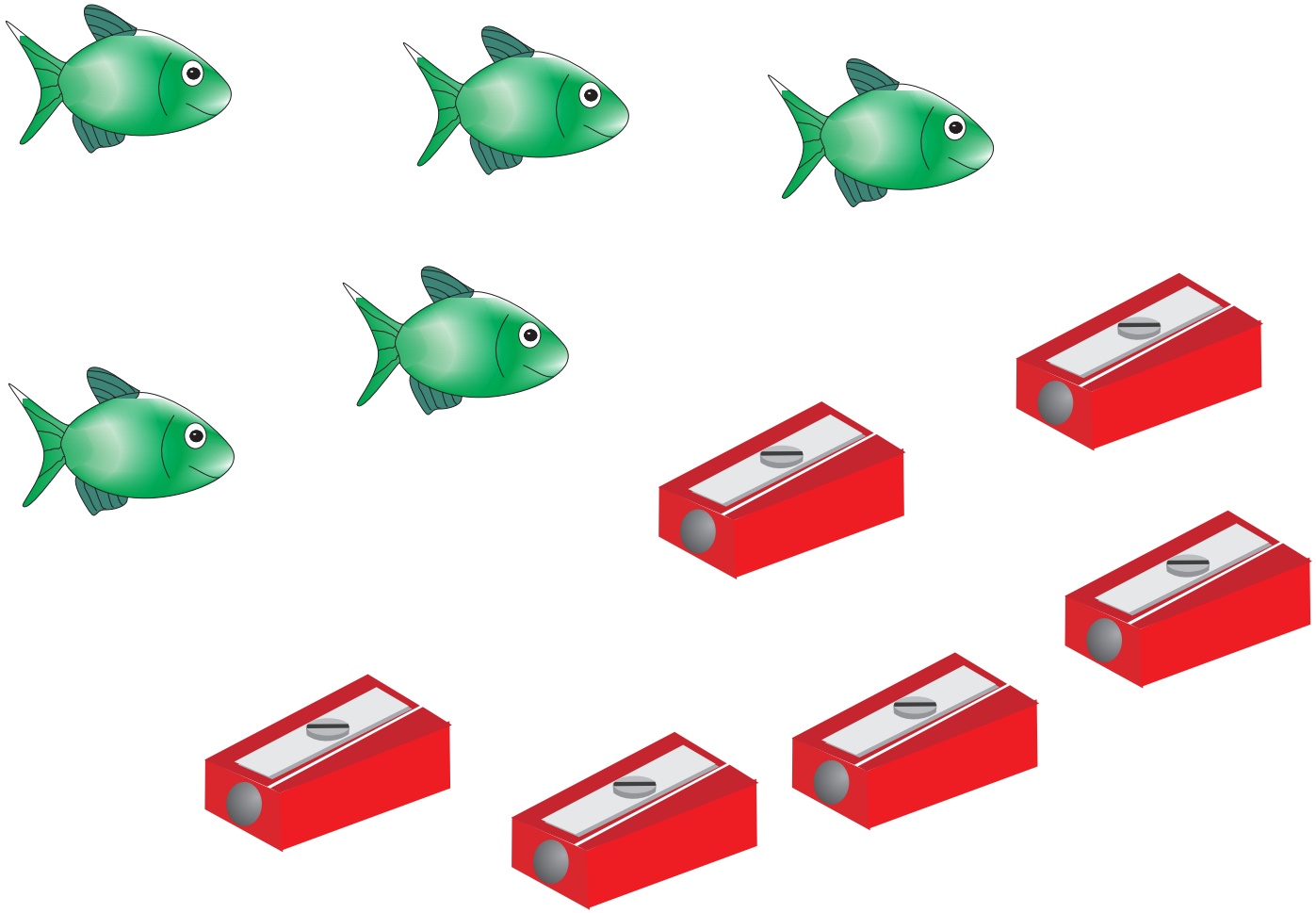

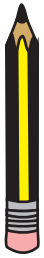

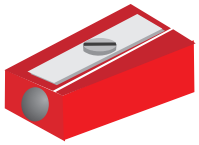

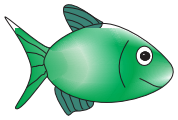

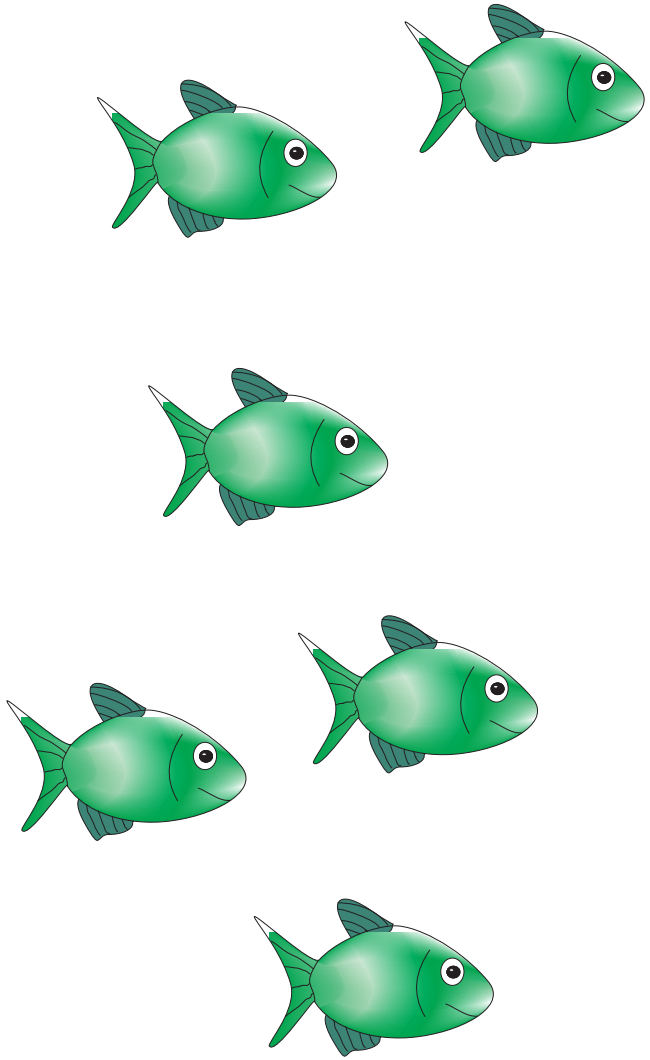

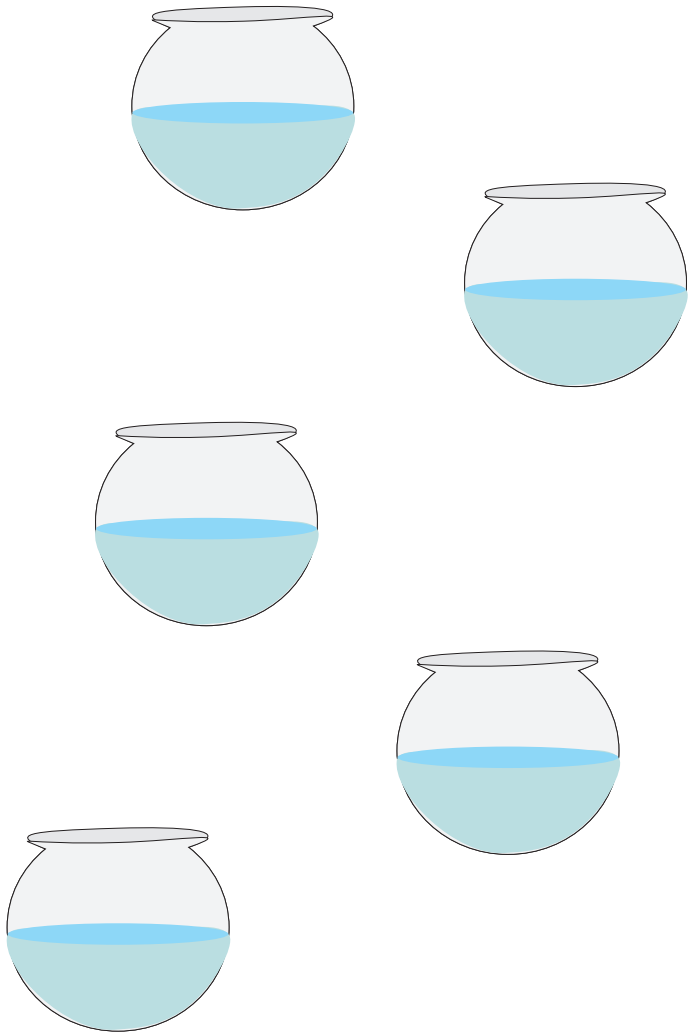

RODEA Y CUENTA LOS QUE SON IGUALES. ESCRIBE DEBAJO LAS CANTIDADES

Tienes más materiales educativos en http://vedoque.blogspot.com

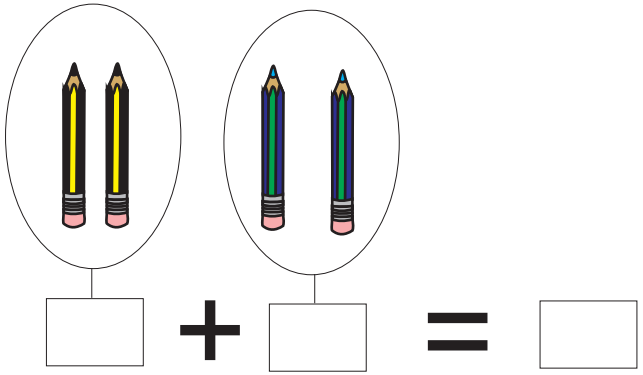

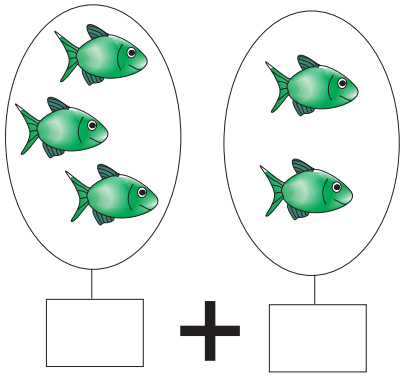

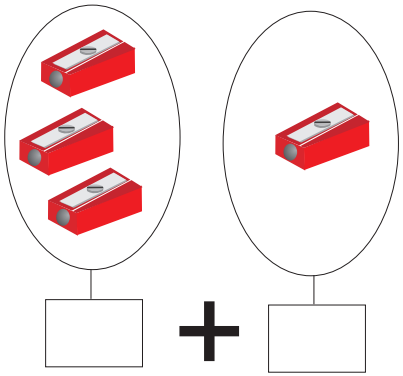

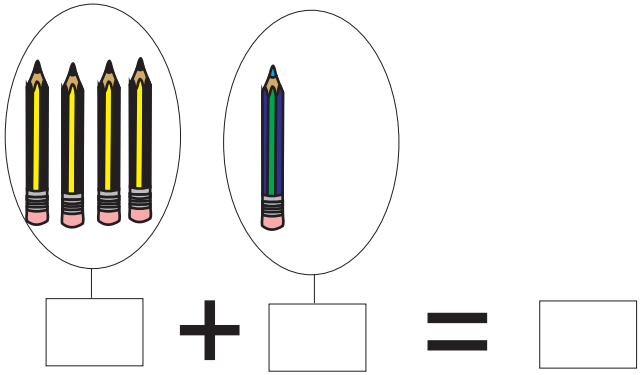

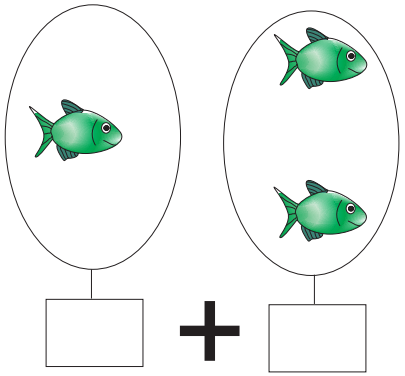

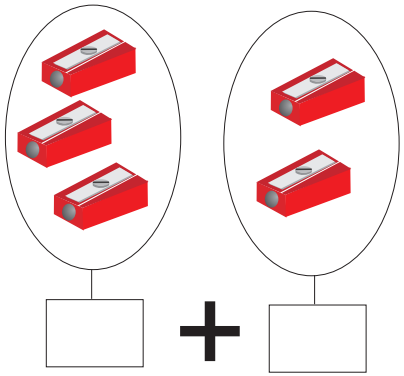

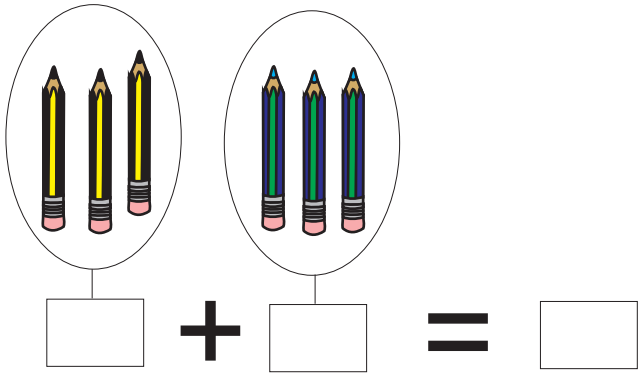

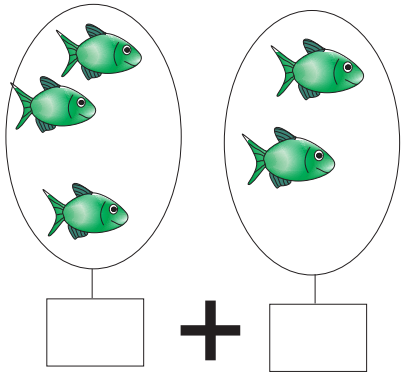

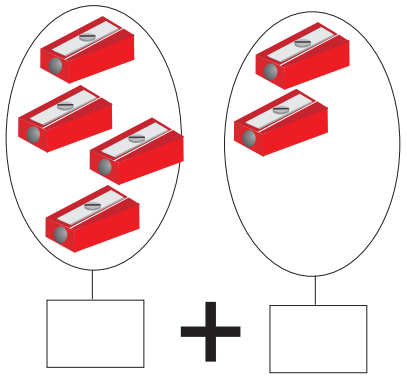

CADA PEZ DEBE TENER UNA PECERA. CUENTA Y DIBUJA LO QUE FALTA

Tienes más materiales educativos en http://vedoque.blogspot.com

Tienes más materiales educativos en http://vedoque.blogspot.com